**Solve each problem.**

**1)**

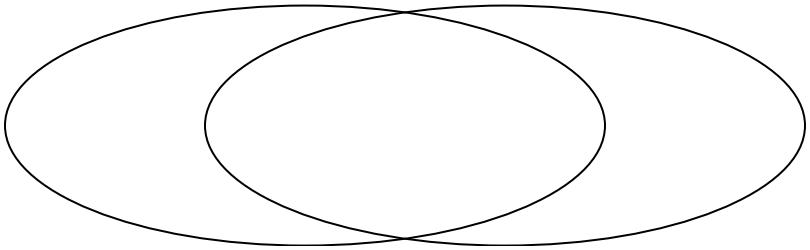

The table below shows the physical traits of different students. Use the chart to fill in the Venn Diagram.

| | Gary | Dan | Lisa | Sam | Mark | Zoe |
|---|---|---|---|---|---|---|
| **Eye Color** | Blue | Blue | Blue | Blue | Green | Blue |
| **Dominant Hand** | Right | Left | Left | Right | Left | Right |

**Blue Eyes** **Left Handed**

**2)**

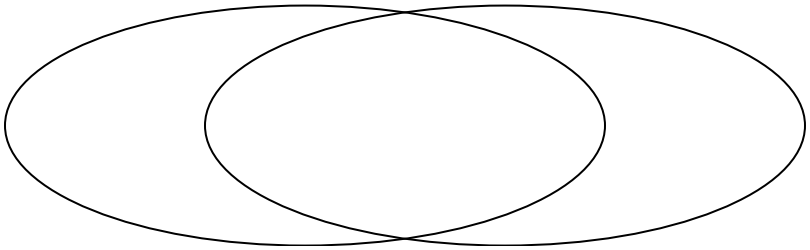

The table below shows the information on several pizza places. Use the chart to fill in the Venn Diagram.

| | Slice of Life | Za Pizza | Italy's Best | John's Pizza | Luigi's Pizza | Oven Baked |
|---|---|---|---|---|---|---|
| **Type** | Chain | Family Owned | Family Owned | Chain | Family Owned | Chain |
| **Delivery** | Free | Free | Free | Pay | Free | Pay |

**Chain Store** **Free Delivery**

**3)**

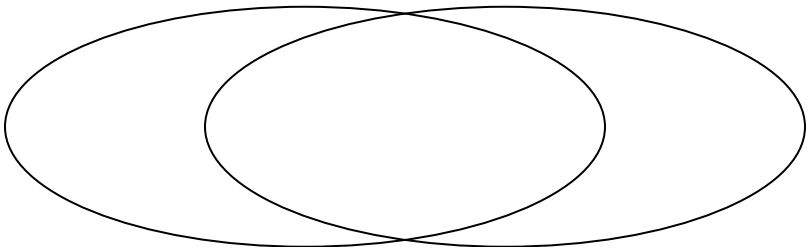

The table below shows the physical traits of several pets in a pet shelter. Use the chart to fill in the Venn Diagram.

| | Sparkles | Lucky | Bubbles | Coco | Alfus | Emily |
|---|---|---|---|---|---|---|
| **Type** | Dog | Dog | Cat | Dog | Cat | Dog |
| **Fur Length** | Long | Long | Short | Long | Short | Short |

**Dog** **Short Hair**

**Solve each problem.**

**1)**

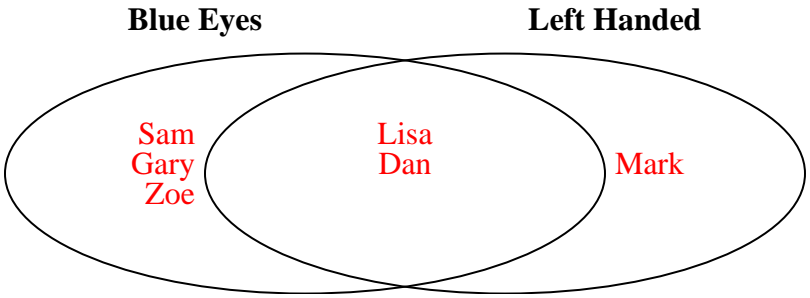

The table below shows the physical traits of different students. Use the chart to fill in the Venn Diagram.

| | Gary | Dan | Lisa | Sam | Mark | Zoe |
|---|---|---|---|---|---|---|
| **Eye Color** | Blue | Blue | Blue | Blue | Green | Blue |
| **Dominant Hand** | Right | Left | Left | Right | Left | Right |

**2)**

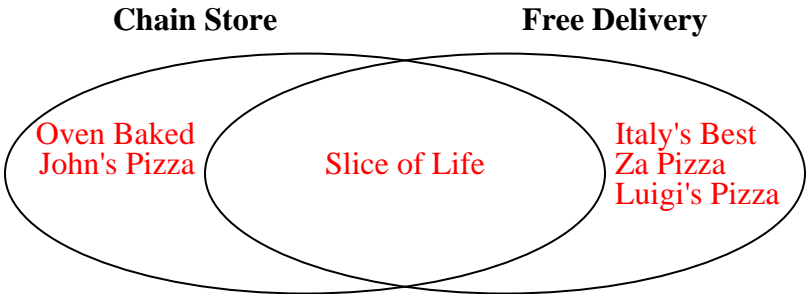

The table below shows the information on several pizza places. Use the chart to fill in the Venn Diagram.

| | Slice of Life | Za Pizza | Italy's Best | John's Pizza | Luigi's Pizza | Oven Baked |
|---|---|---|---|---|---|---|
| **Type** | Chain | Family Owned | Family Owned | Chain | Family Owned | Chain |
| **Delivery** | Free | Free | Free | Pay | Free | Pay |

**3)**

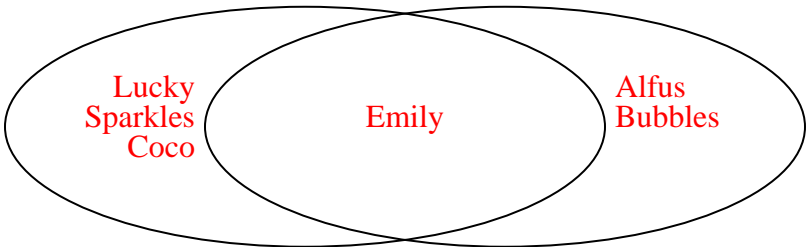

The table below shows the physical traits of several pets in a pet shelter. Use the chart to fill in the Venn Diagram.

| | Sparkles | Lucky | Bubbles | Coco | Alfus | Emily |
|---|---|---|---|---|---|---|
| **Type** | Dog | Dog | Cat | Dog | Cat | Dog |
| **Fur Length** | Long | Long | Short | Long | Short | Short |

1-3 | 67 | 33 | 0